Name _____

Write doubles equations to match the hands.

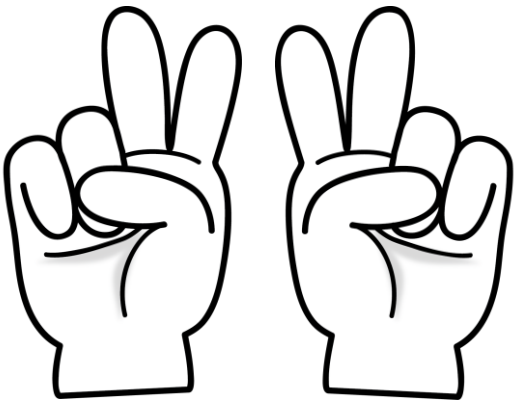

☐ + ☐ = ☐

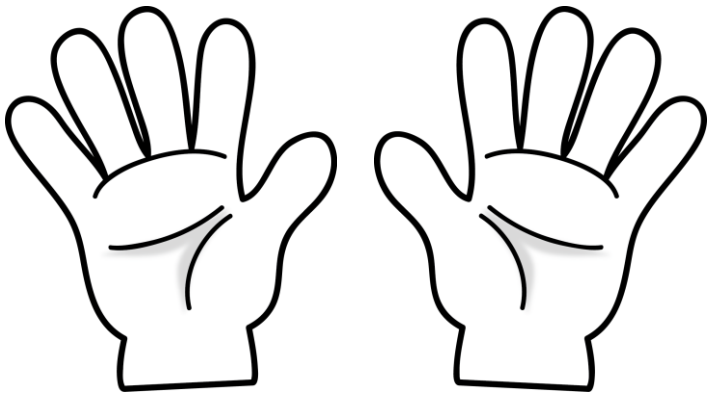

☐ + ☐ = ☐

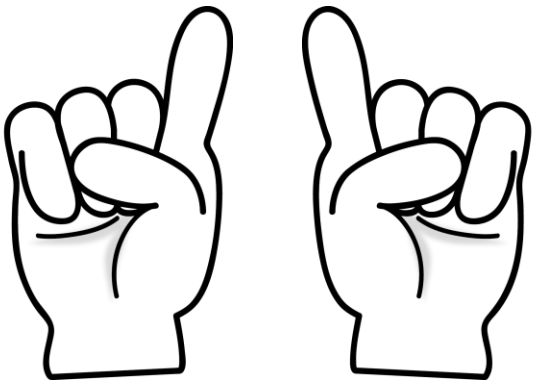

☐ + ☐ = ☐

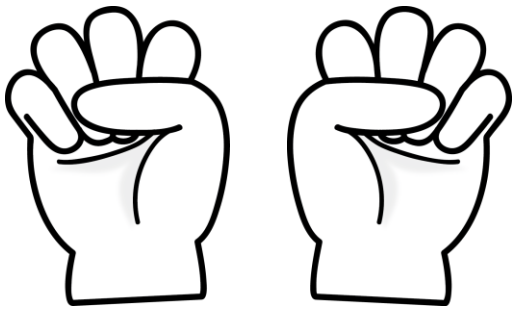

☐ + ☐ = ☐

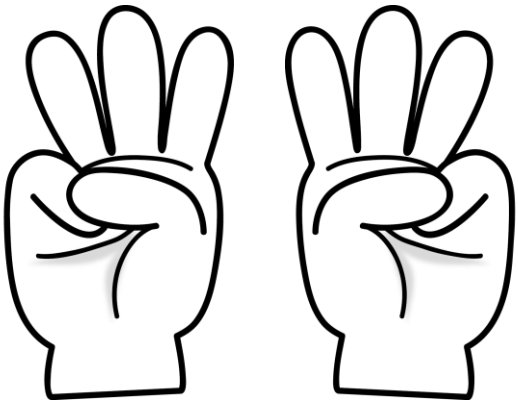

☐ + ☐ = ☐

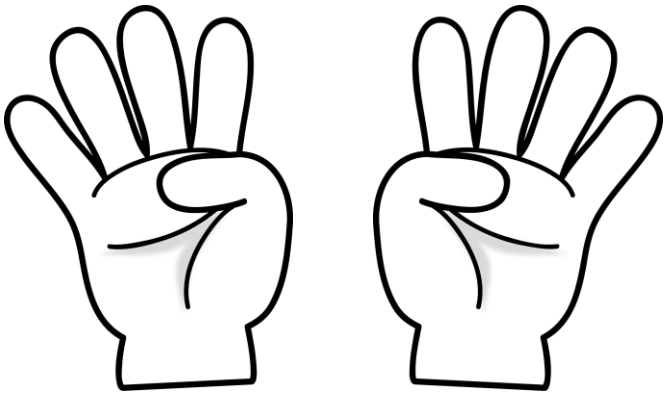

☐ + ☐ = ☐

© 2014 My Happy Place - Susan Jennings