Name _____

fifteen

15

15

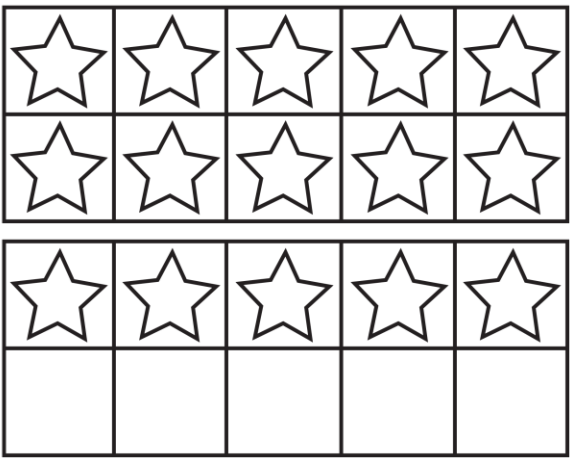

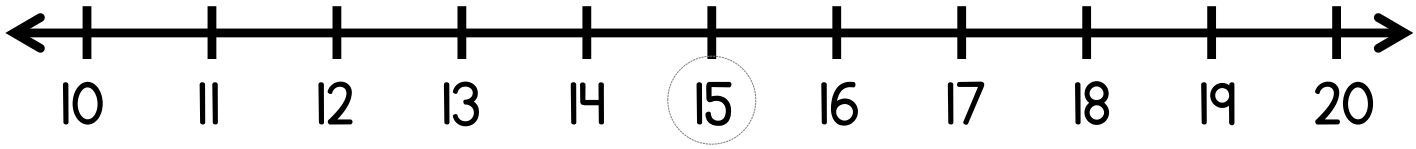

Write the missing numbers.

before	15	after

Draw 15 circles in the ten frames.

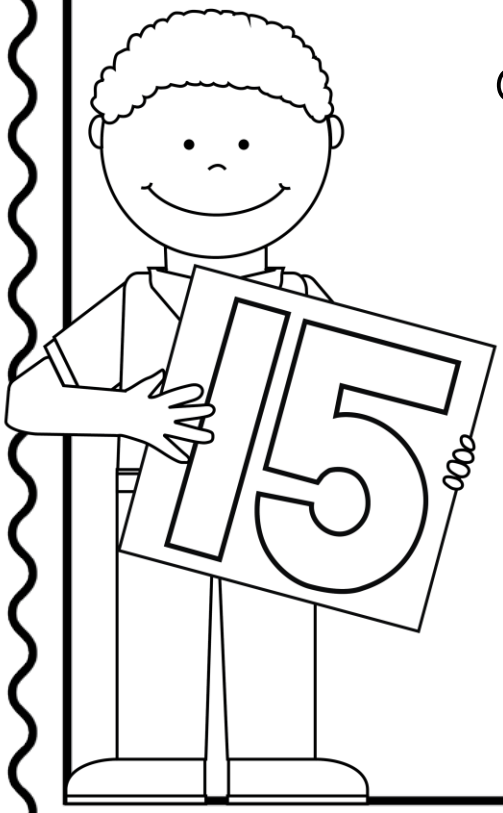

Color 15 blocks.

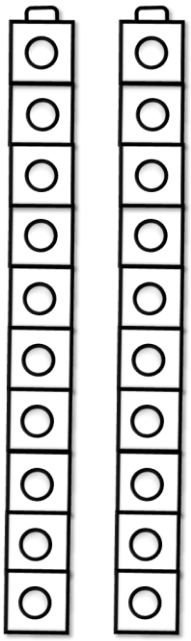

Write the missing numbers.

10 + ☐ = 15

10 + 5 = ☐

© 2014 My Happy Place - Susan Jennings

Name _____

Count On!

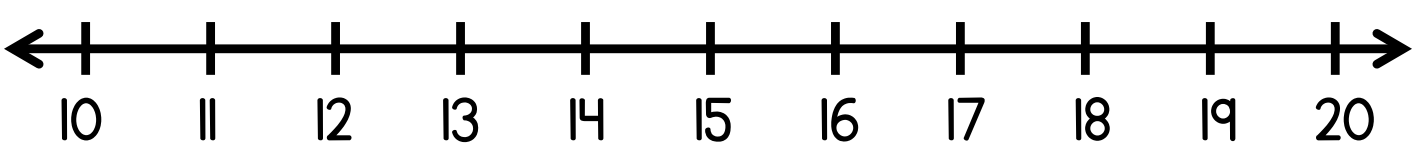

Write the missing numbers.

12	13	14	15
10			
17			
15			
13			

© 2014 My Happy Place - Susan Jennings