Name _____

# Count On!

Write the missing numbers.

| | |
|---|---|
| 1 2 3 | 4 |
| 6 | 7 |
| 0 | 5 |
| 3 | 8 |
| 2 | 1 |

0 1 2 3 4 5 6 7 8 9 10

© 2014 My Happy Place - Susan Jennings

Name _____

# More or Less

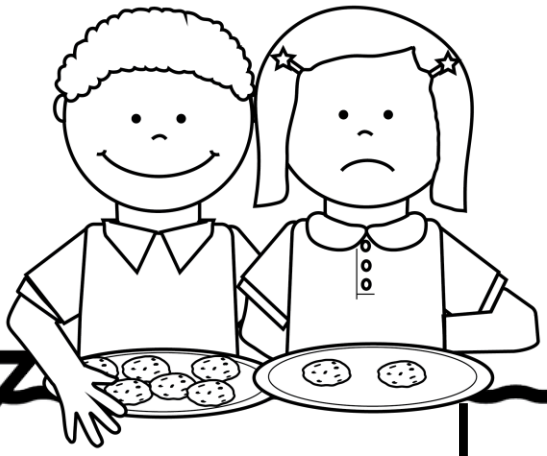

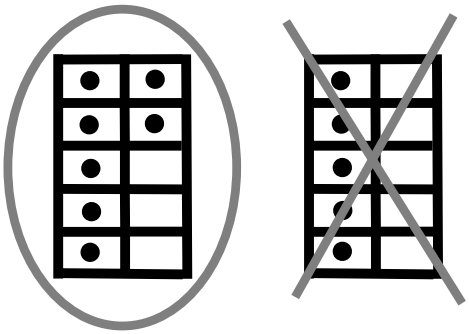

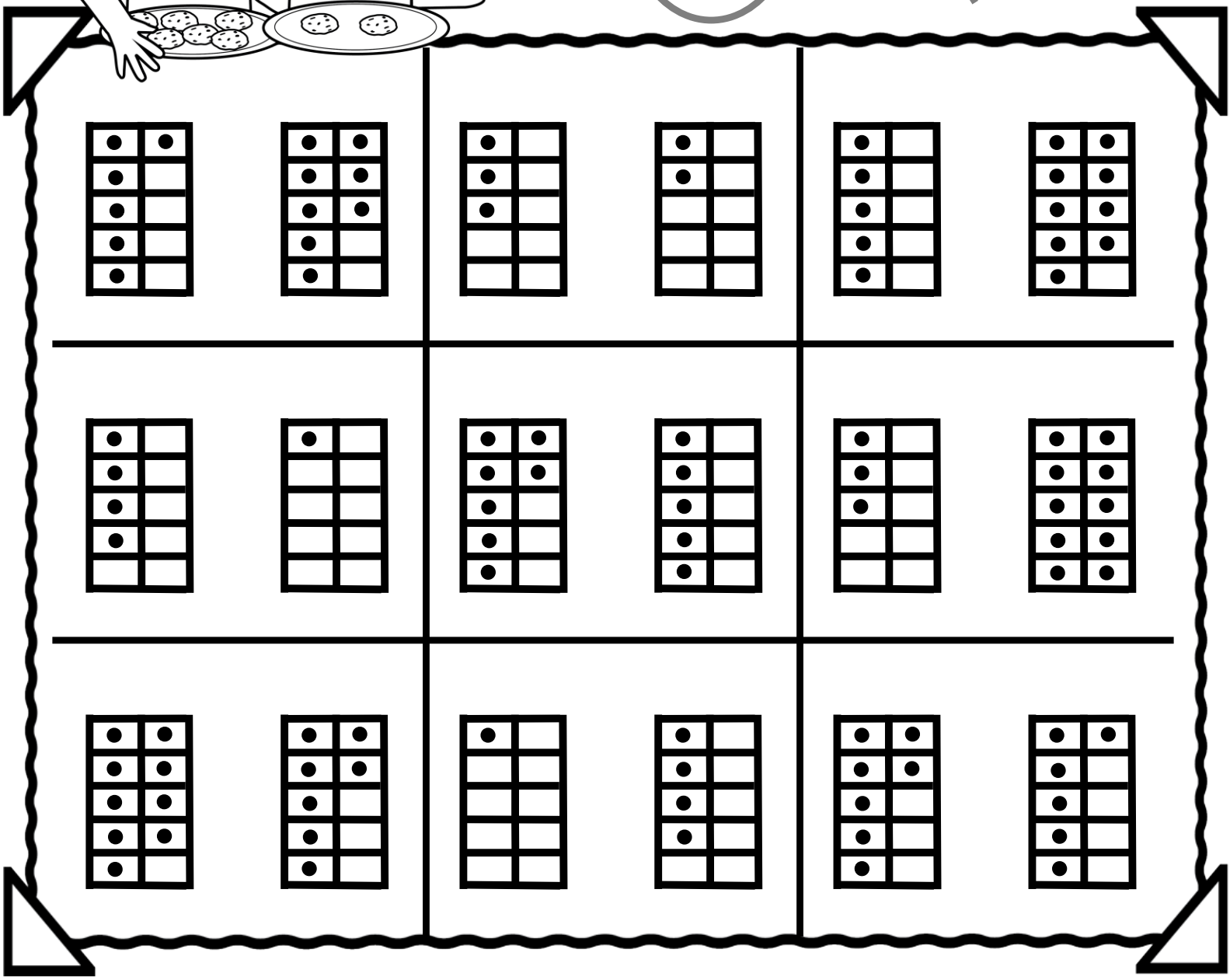

In each pair, circle the ten frame with more dots.
X the ten frame with fewer dots.

© 2014 My Happy Place - Susan Jennings